Algebra 2 Exam Review Chapters 4-5-9 Name:_____

Chapter 4: Exponential and Logarithmic Functions

Know How to…….

- Graph Exponential ($y = 2^x$) and Log ($y = \log_3 x$) Functions
    - Asymptotes and Domain and Range
- Value of e
- Simplify exponents: know rules
- Interest Compounded continuously: $A = Pe^{rt}$
- Evaluate logs
- Expand logs/Condense logs
- Change of Base
- Solve Exponential Equations/ Solve Log Equations

Chapter 5: Rational Functions

- Inverse Variation
- Graph: list Vertical Asymptote, Horizontal Asymptote
- Add, Subtract, Multiply, Divide Fractions
- Solve equations with fractions
- Determine if function is odd or even

Chapter 9: Trigonometric Functions

- Evaluate 6 trig functions
- Solve triangles using trig
- Trig functions of special angles
- Find the angle using inverse
- Law of Sines
- Law of Cosines

CH 4: Graph the function. State the domain and range

1.

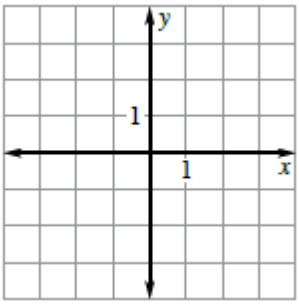

$y = 3 \bullet 2^{x-3}$

2.

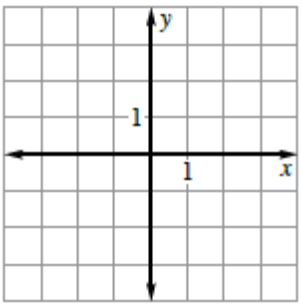

$y = \left(\frac{3}{4}\right)^x$

3.

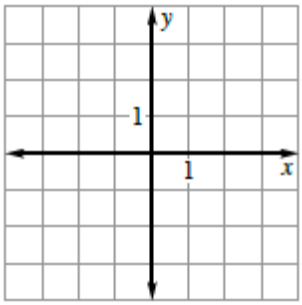

$y = e^x$

Simplify the expression.

4. $4e^3 \bullet e^5$

5. $(-4e^{2x})^3$

6. $\frac{e^{5x}}{4e^2}$

7. $\frac{9e^{6x}}{3e^{4x}}$

Graph the function. State the domain and range.

8.

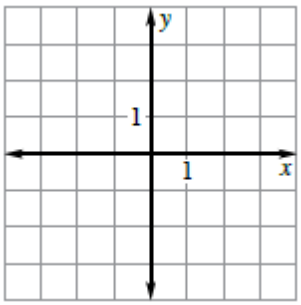

$y = 3e^x$

9.

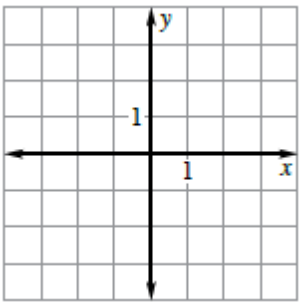

$y = 2e^{-4x}$

10. You deposit $3000 in an account that pays 5% annual interest compounded continuously. What is the balance after 2 years?

Evaluate the logarithm without using a calculator.

11. $\log_2 8$

12. $\log_6 1$

13. $\log_5 5$

14. $\log_{1/3} 27$

Graph the function. State the domain and range.

15.

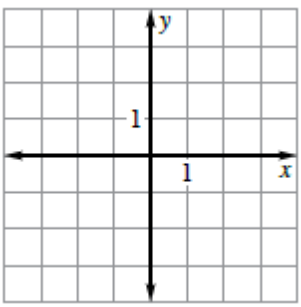

$y = \log_5 x$

16.

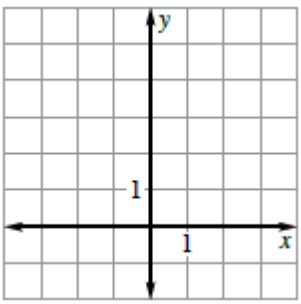

$y = \ln x + 3$

17.

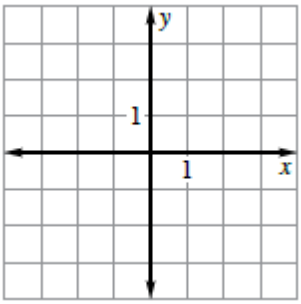

$y = \log(x + 1) - 2$

Expand the expression.

18. $\log_3 4x$

19. $\ln 4x^2y^5$

Condense the expression.

20. $\log_5 24 - \log_5 6$

21. $\log_8 6 + 2\log_8 3$

Use the change-of-base formula to evaluate the logarithm.

22. $\log_4 12$

23. $\log_9 18$

Solve the equation.

24. $3^{x+1} = 27^{x+3}$

25. $e^x = 5$

26. $2^{3x} + 9 = 25$

27. $4^{x+1} - 7 = 14$

28. $\log_6 (5x + 8) = \log_6(13x)$

29. $\ln (4x - 2) = \ln(8x)$

30. $9 \ln x = 54$

31. $\log_3(x + 7) = 3$

Chapter 5: Rational Functions

The variables *x* and *y* vary inversely. Use the given values to write an equation relating *x* and *y*. Then, find *y* when *x* = –2.

32. $x = 7$, $y = 2$

33. $x = 3$, $y = -8$

Graph the function.

34.

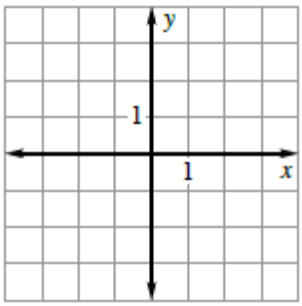

$y = \dfrac{5}{4x}$

35.

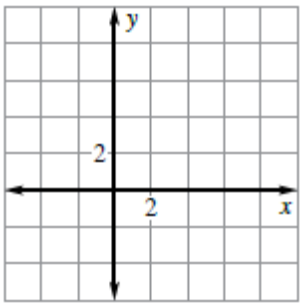

$y = \dfrac{5}{x-3} + 1$

36.

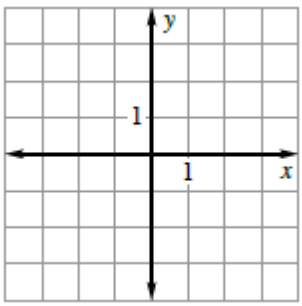

$y = \dfrac{3x}{4x+1}$

Perform the indicated operation and simplify.

37. $\dfrac{x^2-2x-15}{x^2+x-12} \bullet \dfrac{2x^2-6x}{x^3+3x^2}$

38. $\dfrac{x^2-10x+21}{x^2-4} \bullet \dfrac{x-2}{x-7}$

39. $\dfrac{x^2+8x+12}{x^2-4} \div \dfrac{x^2+10x+24}{x^2+x-6}$

Perform the indicated operation and simplify.

40. $\frac{1}{x+3}+\frac{1}{x-3}$

41. $\frac{4}{x-4}-\frac{3}{x+2}$

42. $\frac{5x+4}{x^2-64}+\frac{3}{x-8}$

Solve the equation.

43. $\frac{x-3}{x-2}=\frac{9}{x+6}$

44. $\frac{x-6}{x-4}-\frac{3x-2}{x-4}=4$

45. $\frac{3x+9}{x^2-9}=\frac{2x+7}{x-3}$

CH 9: Evaluate the six trig functions of angle θ.

46.

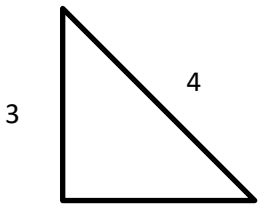

47. Sin $\boldsymbol{\theta} = \frac{6}{11}$

48. Solve $right\ \Delta ABC$, if B = 23° and a = 12.

49. Solve if cos ɵ = .23 and 90 < ɵ < 180

50. Solve $\sin^{-1}\frac{\sqrt{2}}{2}$

51. Solve ΔABC if A = 107°, B = 25° and b = 15

52. a = 12, b = 27, and c = 2